



工作紙 3 – 繪畫四邊形

請根據指示繪畫四邊形


1. 正方形




2. 長方形




3. 鵝形




4. 菱形




5. 梯形




6. 平行四邊形




7. 正方形




8. 長方形




9. 鵝形




10. 四邊相等及四角相等




11. 只得一組對邊平行



12. 只得一組對角相等



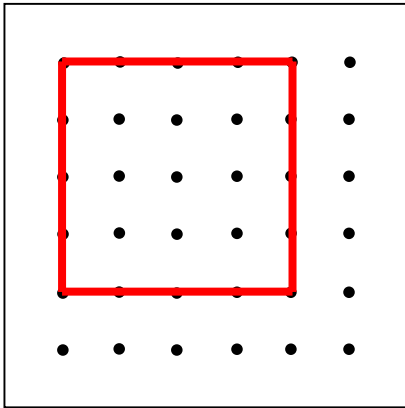
13. 兩組對角相等及兩組對邊平行，但沒有直角



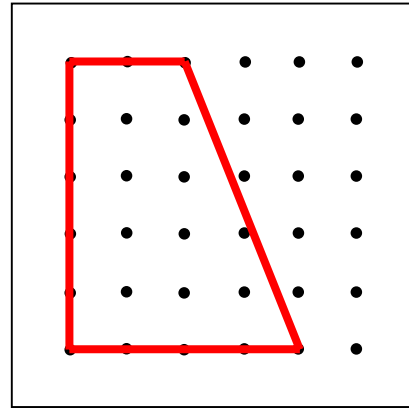
工作紙 3 – 繪畫四邊形 (答案舉例)

1–9 題 (略)

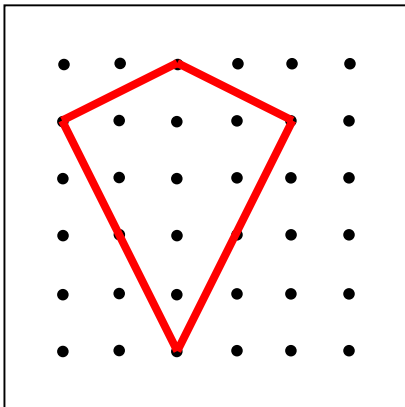
10. 四邊相等及四角相等



11. 只得一組對邊平行



12. 只得一組對角相等



13. 兩組對角相等及兩組對邊平行，但沒有直角

